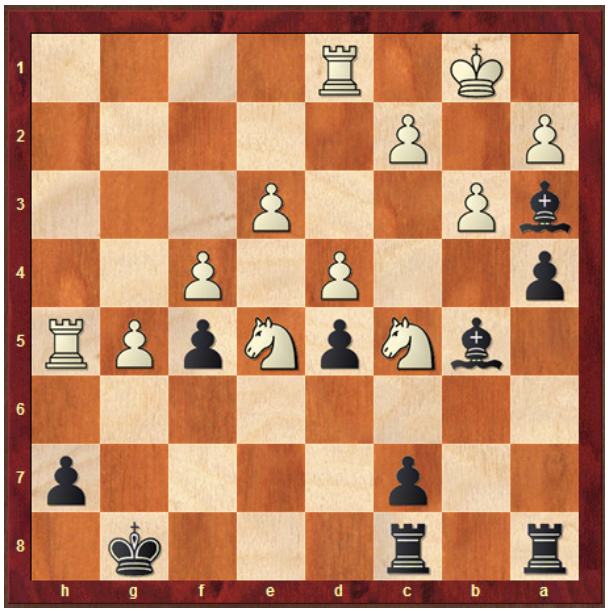

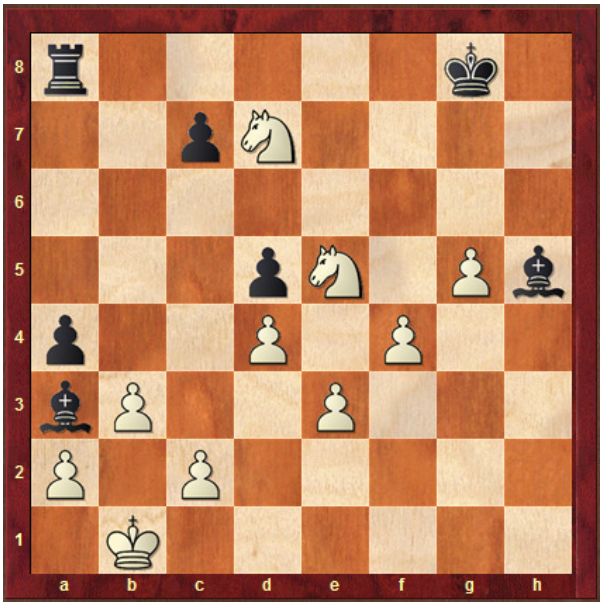

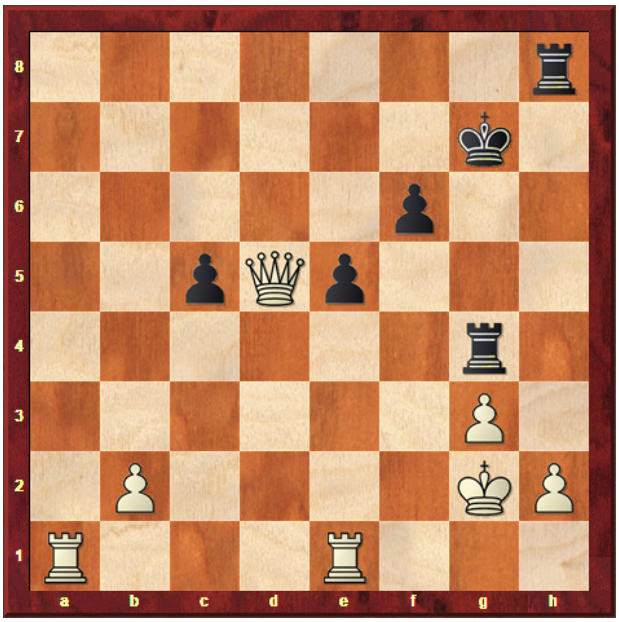

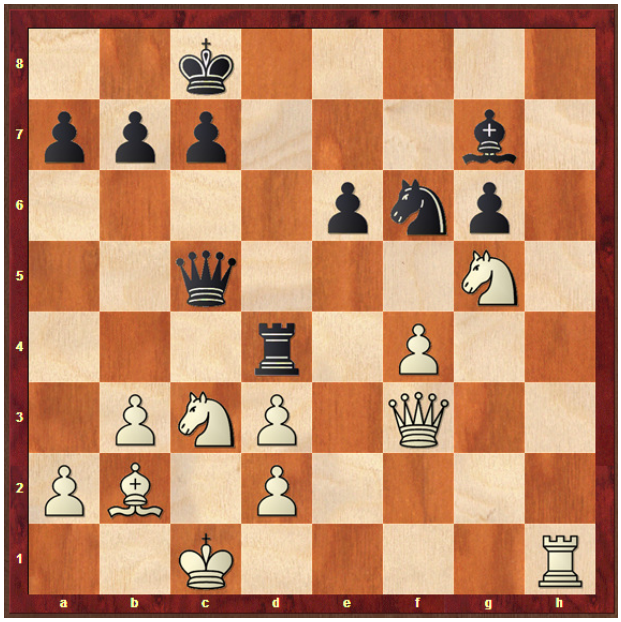

Forks Challenge #1

Directions: You are playing as the color that is set up at the bottom of each board position. Find the correct move that makes use of the chess concept called Forks and explain why this move is a strong move.

©2018 www.hendermonger.com

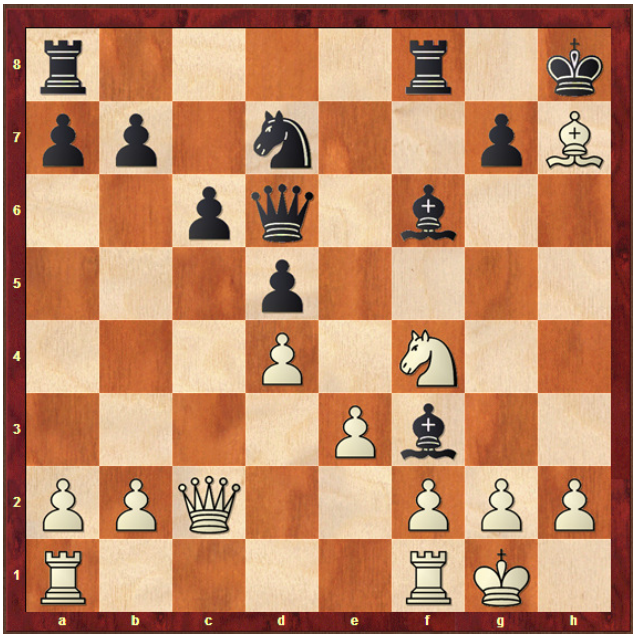

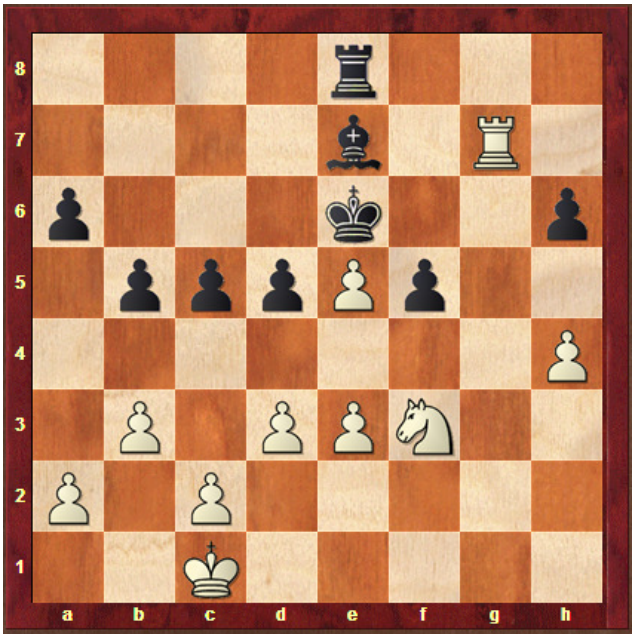

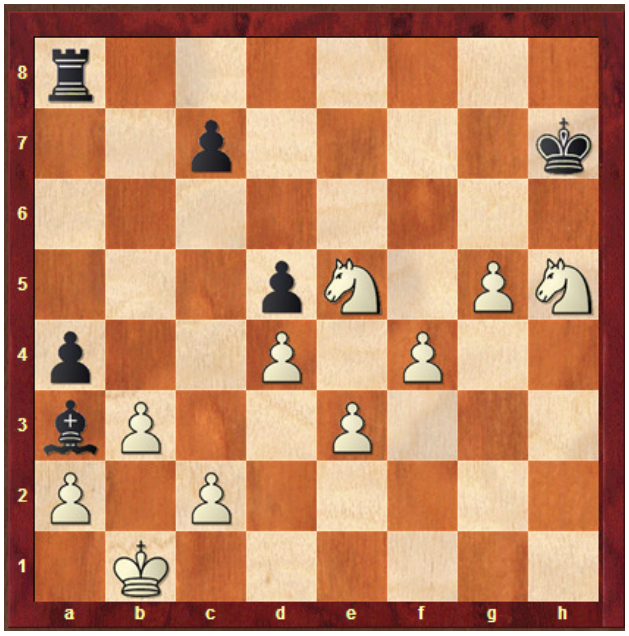

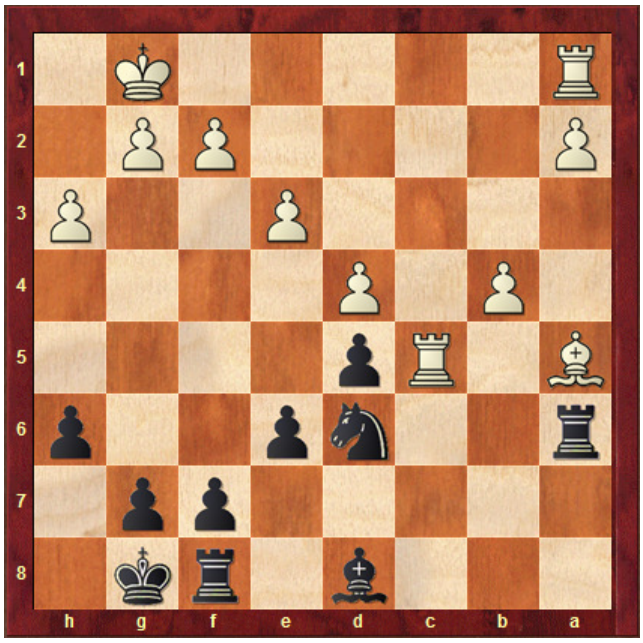

Forks Challenge #2

Directions: You are playing as the color that is set up at the bottom of each board position. Find the correct move that makes use of the chess concept called Forks and explain why this move is a strong move.

©2018 www.hendermonger.com

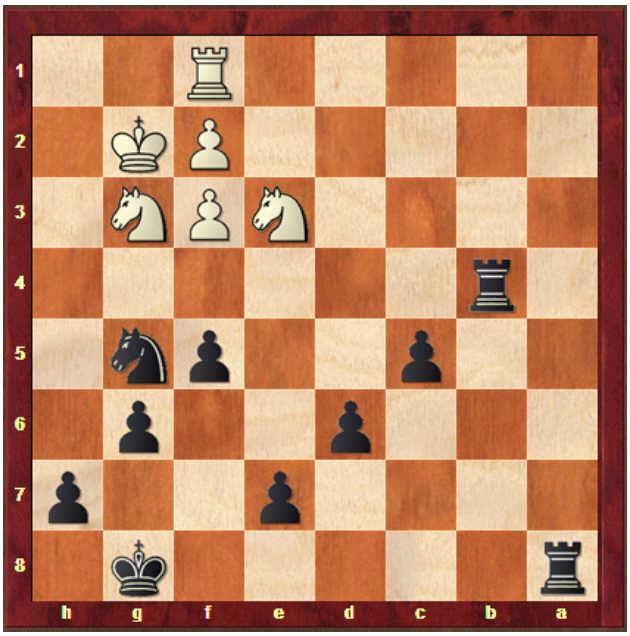

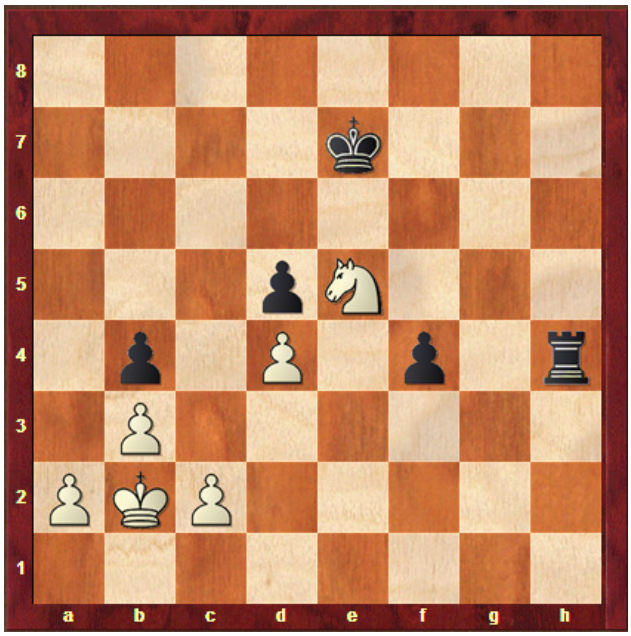

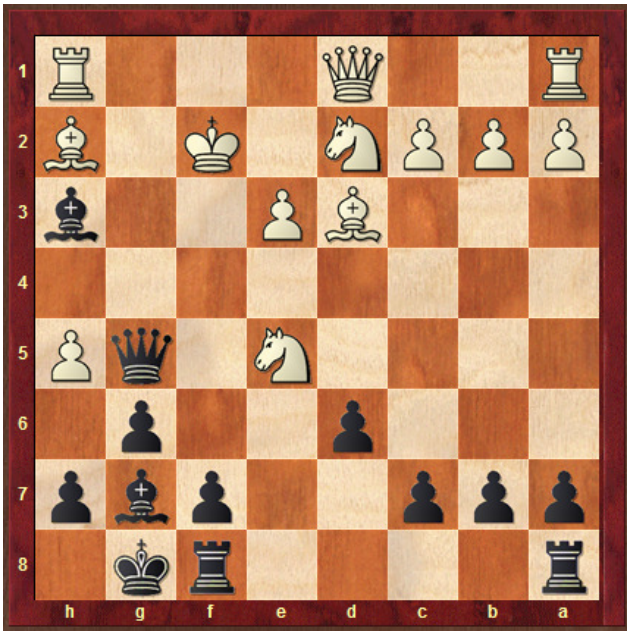

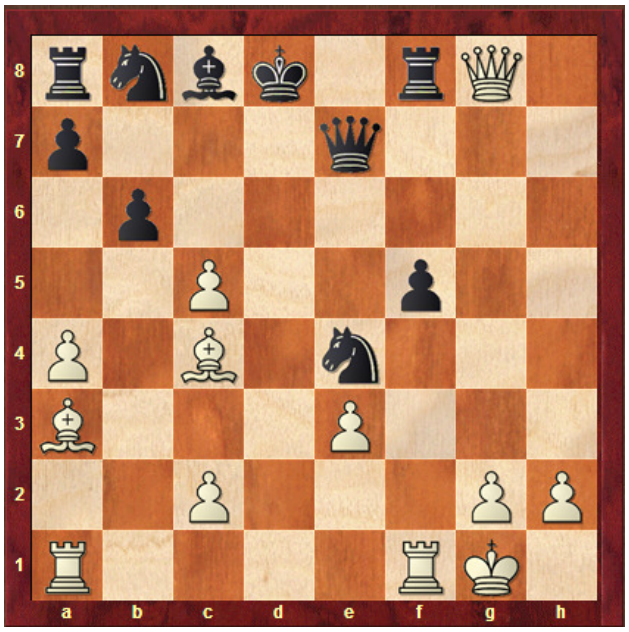

Forks Challenge #3

Directions: You are playing as the color that is set up at the bottom of each board position. Find the correct move that makes use of the chess concept called Forks and explain why this move is a strong move.

©2018 www.hendermonger.com

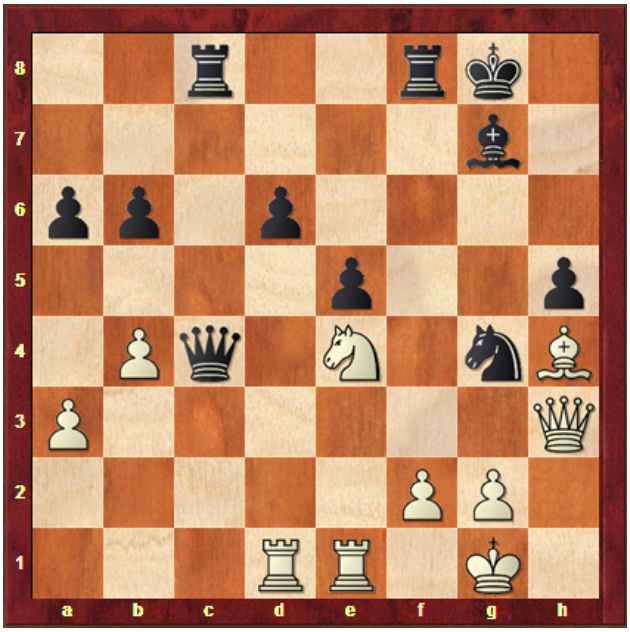

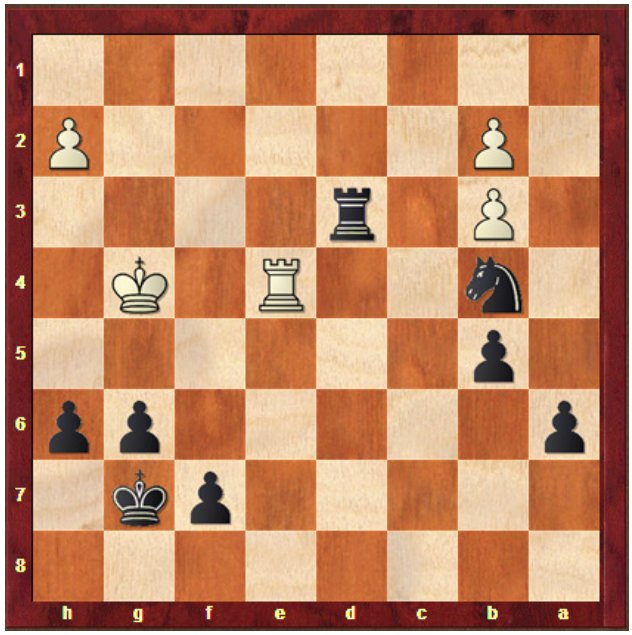

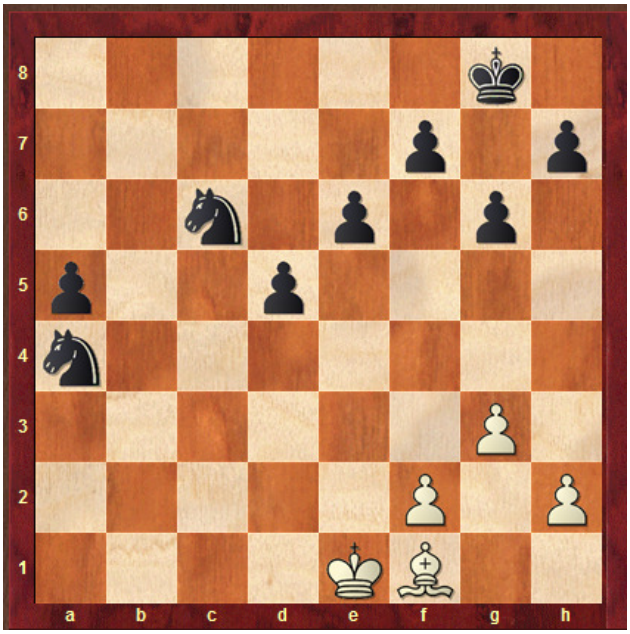

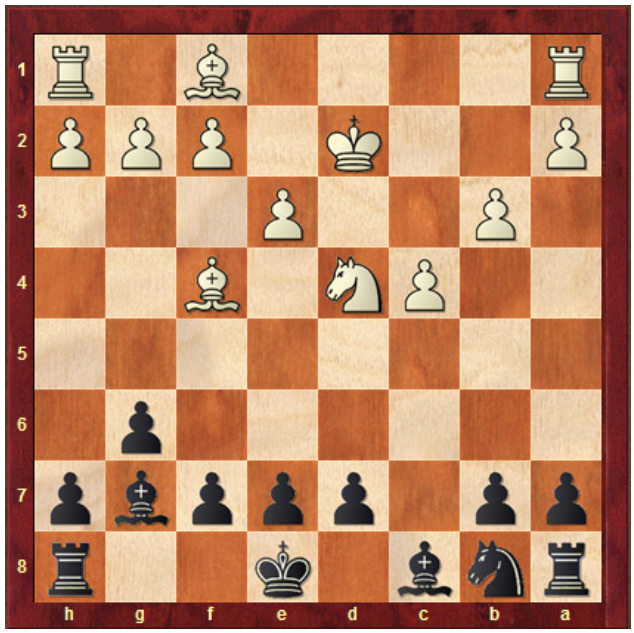

Forks Challenge #4

Directions: You are playing as the color that is set up at the bottom of each board position. Find the correct move that makes use of the chess concept called Forks and explain why this move is a strong move.

©2018 www.hendermonger.com

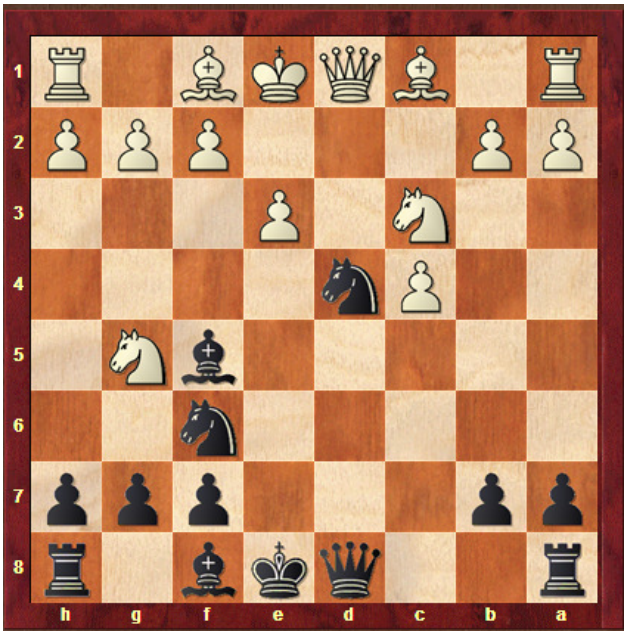

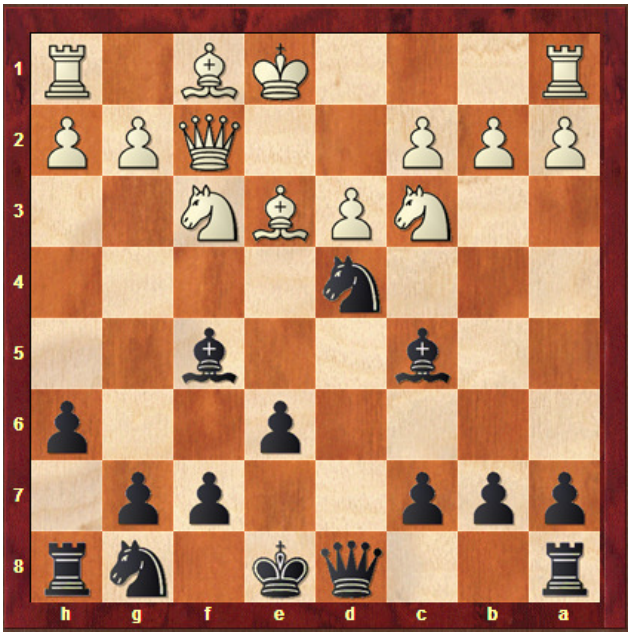

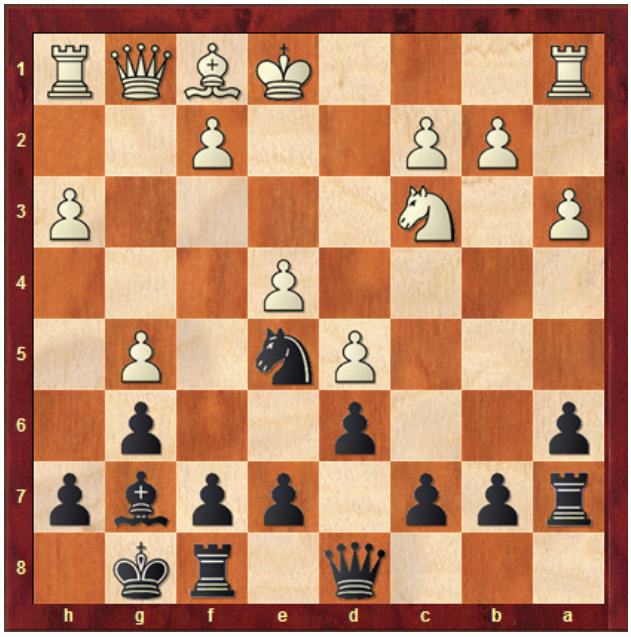

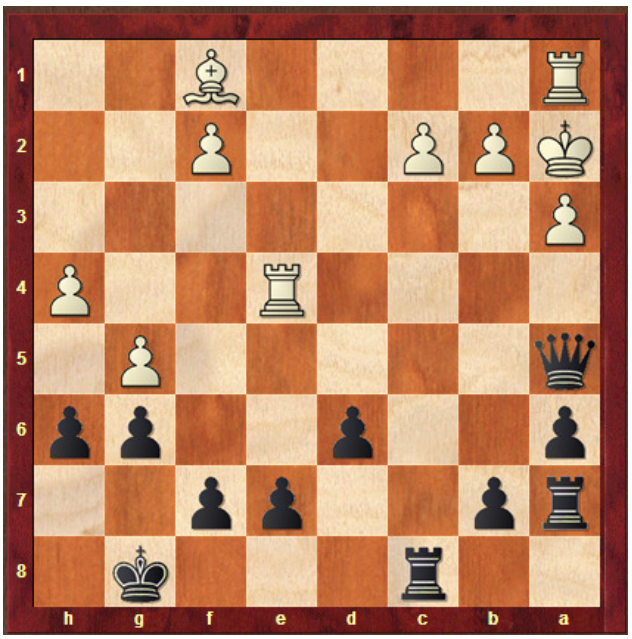

Forks Challenge #5

Directions: You are playing as the color that is set up at the bottom of each board position. Find the correct move that makes use of the chess concept called Forks and explain why this move is a strong move.

©2018 www.hendermonger.com

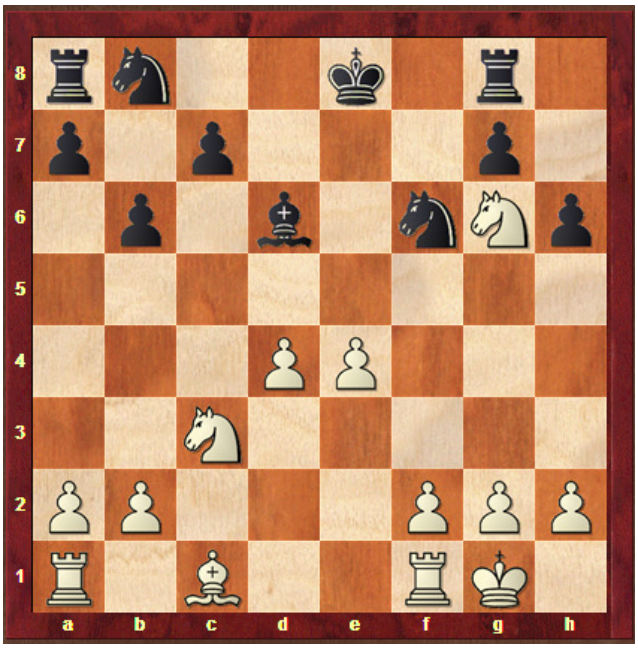

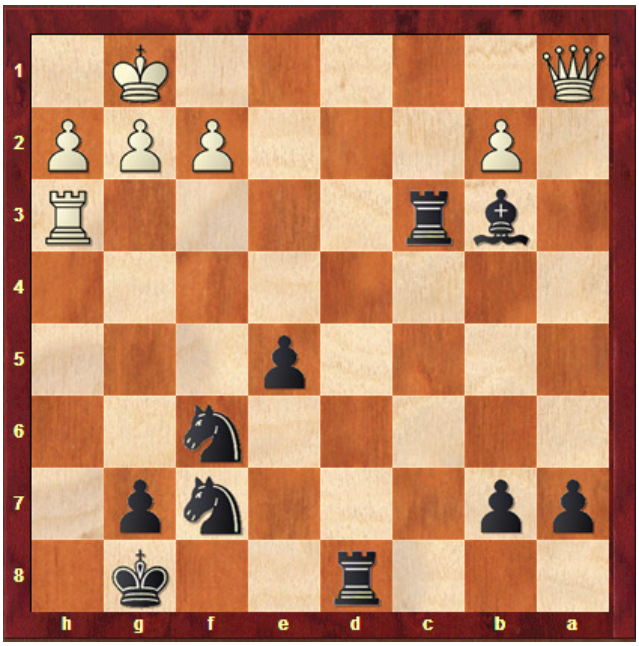

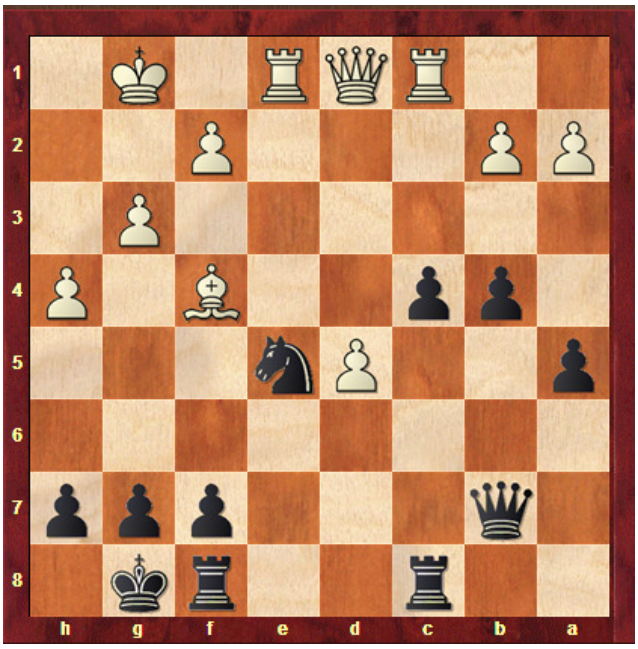

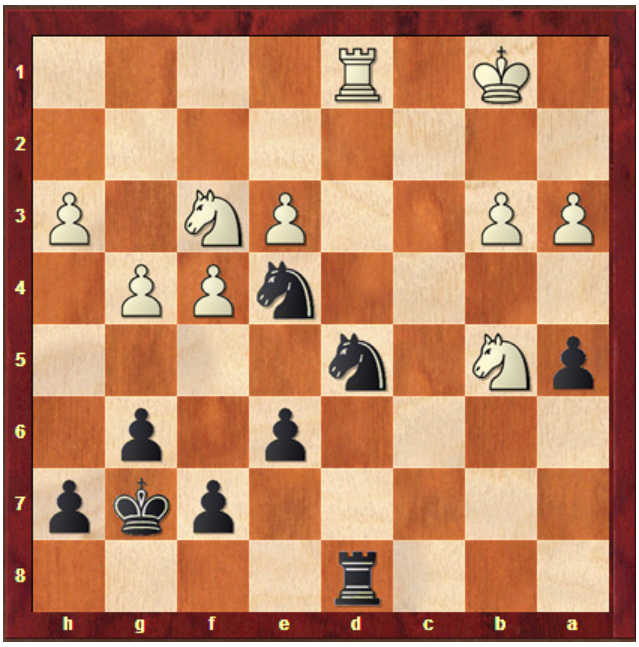

Forks Challenge #6

Directions: You are playing as the color that is set up at the bottom of each board position. Find the correct move that makes use of the chess concept called Forks and explain why this move is a strong move.

©2018 www.hendermonger.com

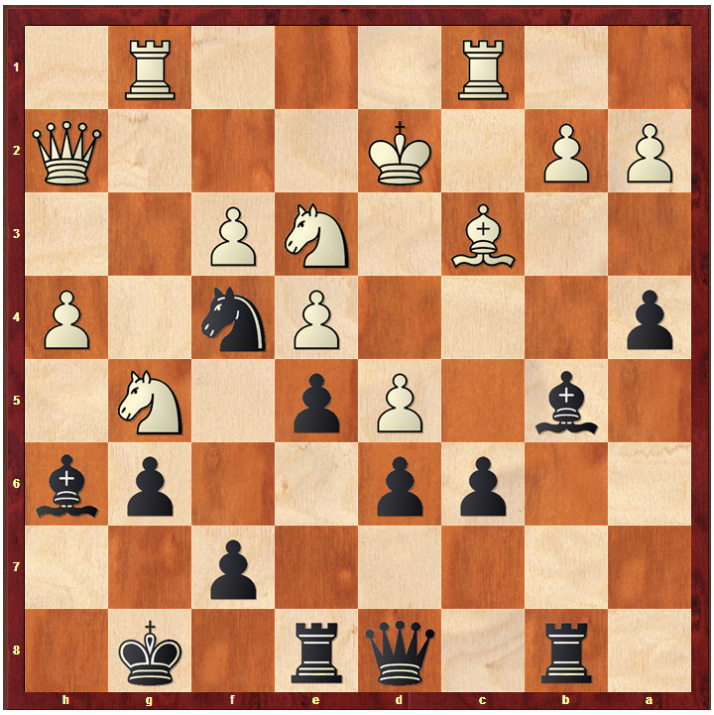

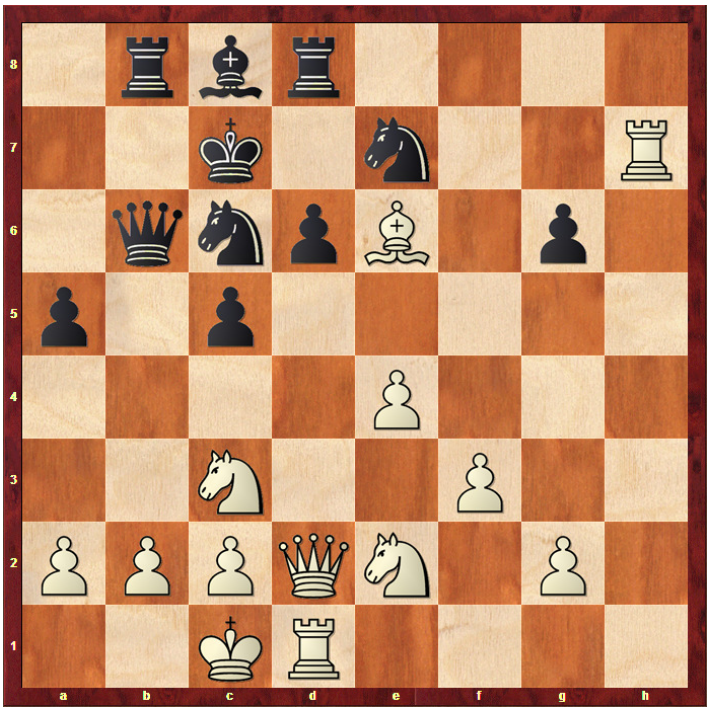

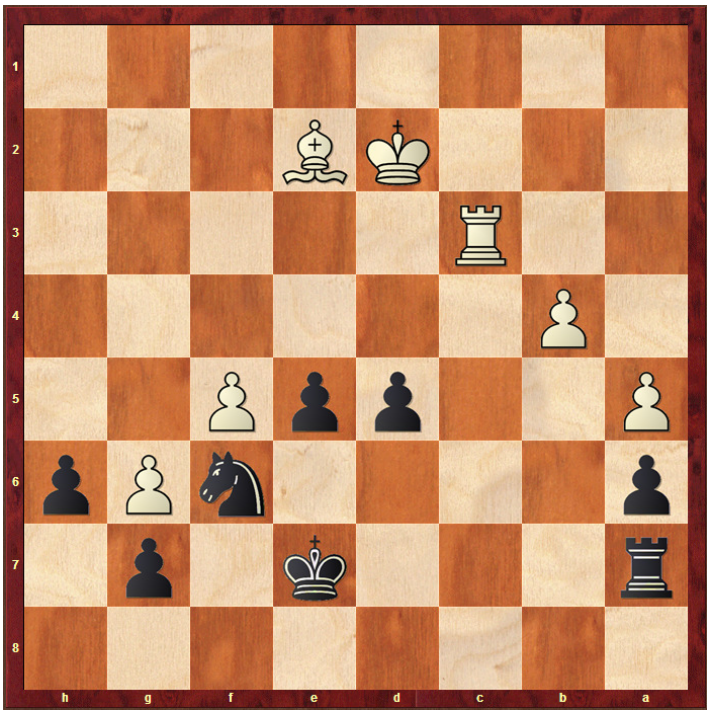

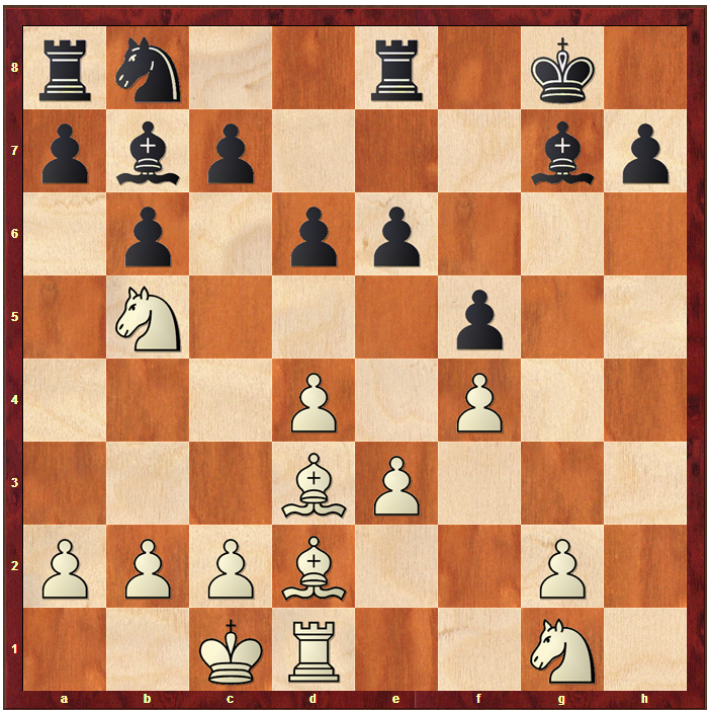

Forks #7

Directions: You are playing as the color that is set up at the bottom of each board position. Find the correct move that makes use of the chess concept called Forks and explain why this move is a strong move.

©2018 www.hendermonger.com

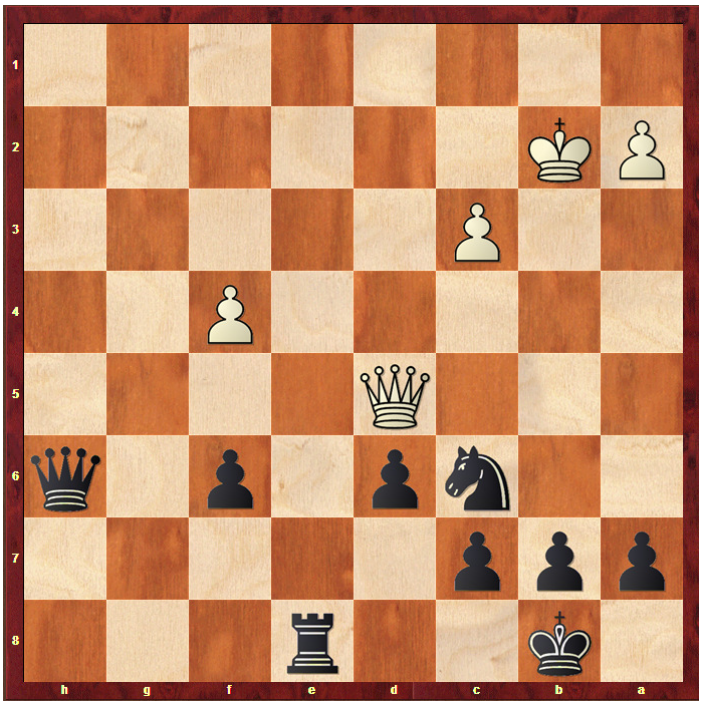

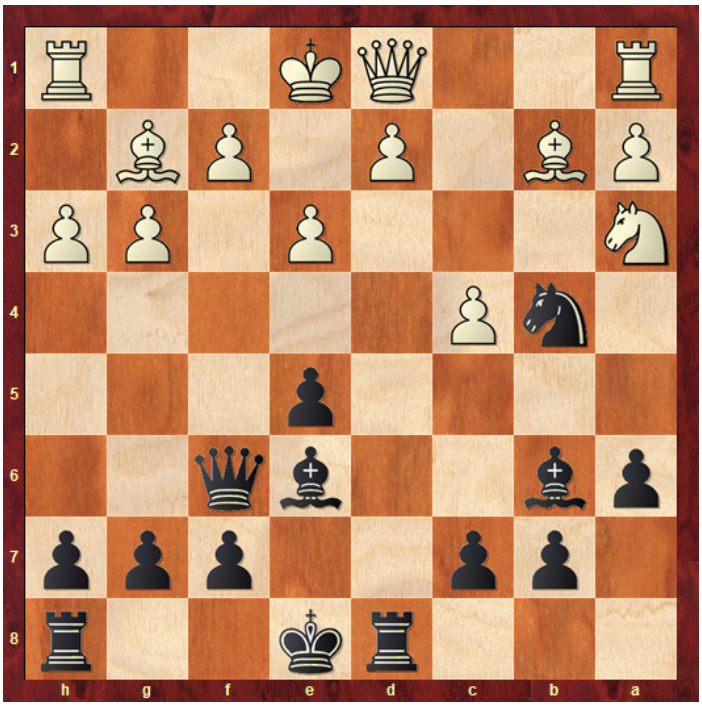

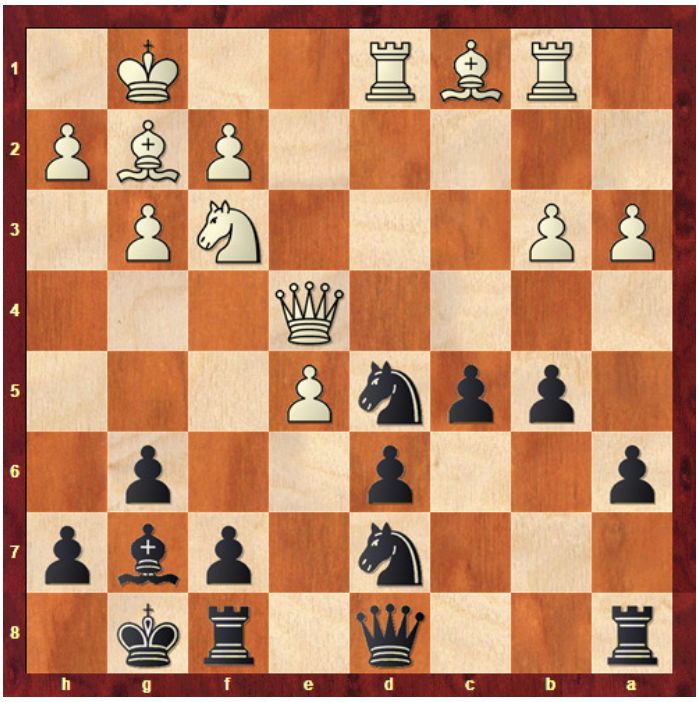

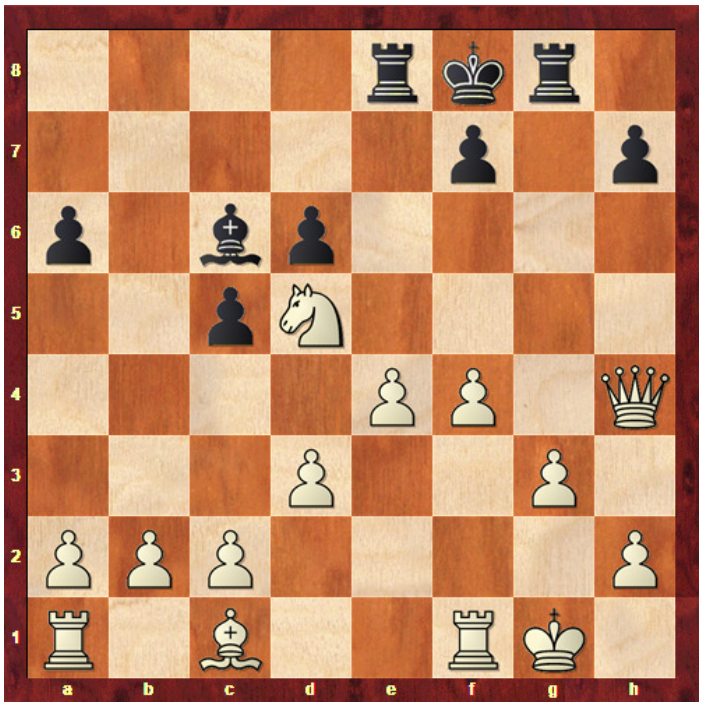

Forks #8

Directions: You are playing as the color that is set up at the bottom of each board position. Find the correct move that makes use of the chess concept called Forks and explain why this move is a strong move.

©2018 www.hendermonger.com

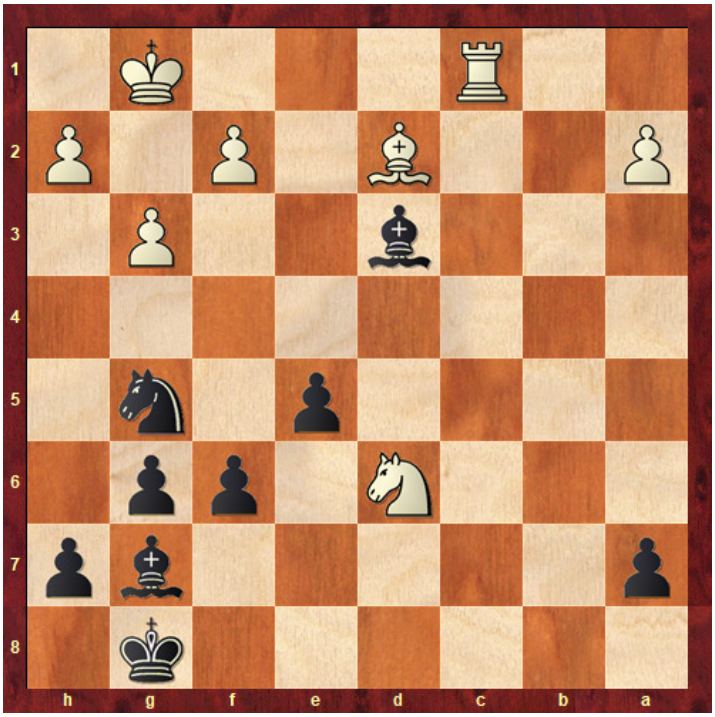

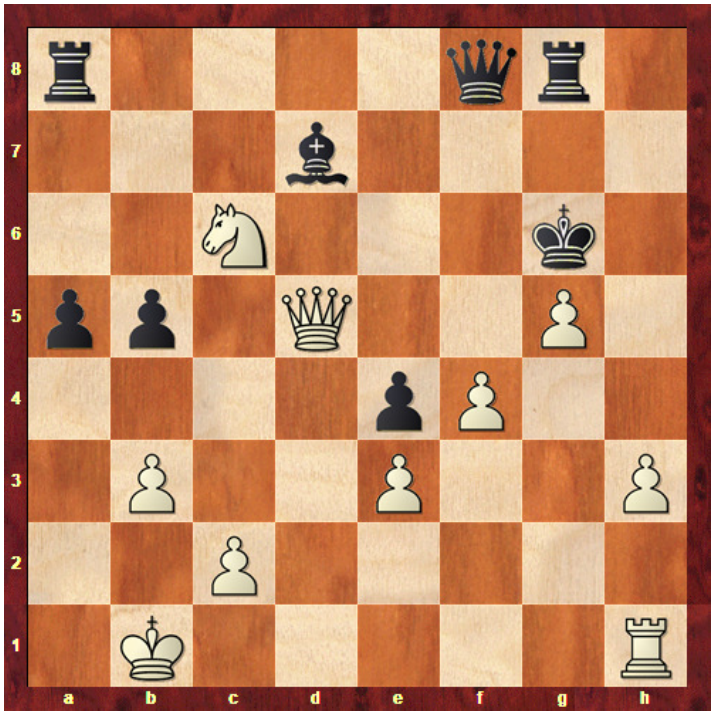

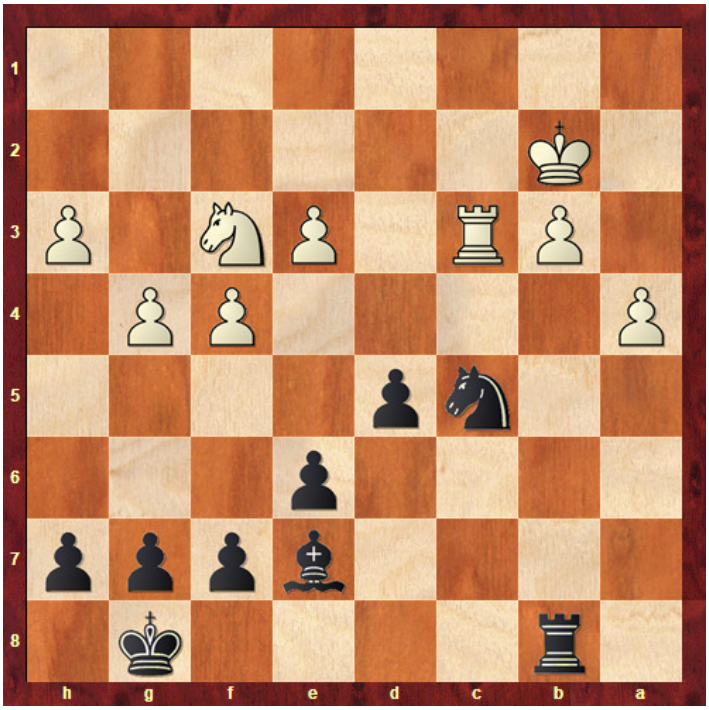

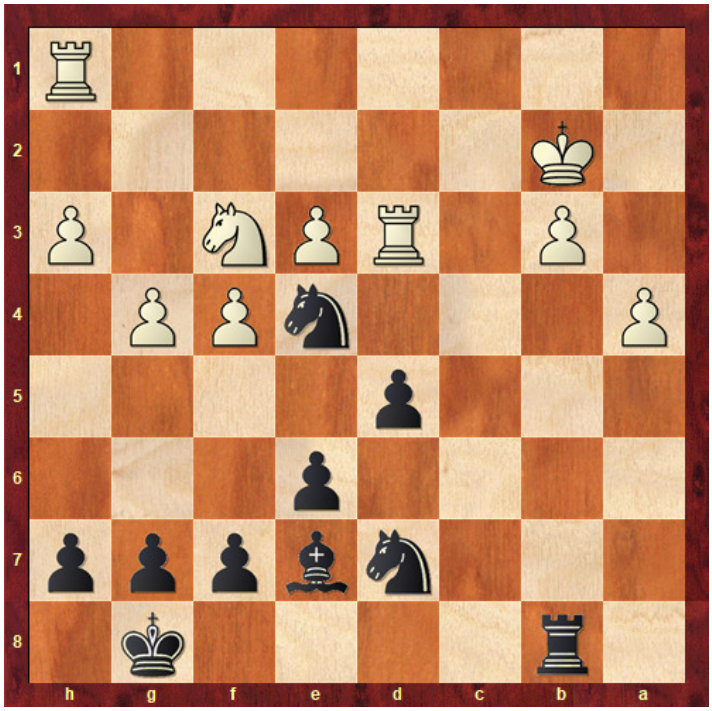

Forks #9

Directions: You are playing as the color that is set up at the bottom of each board position. Find the correct move that makes use of the chess concept called Forks and explain why this move is a strong move.

©2018 www.hendermonger.com

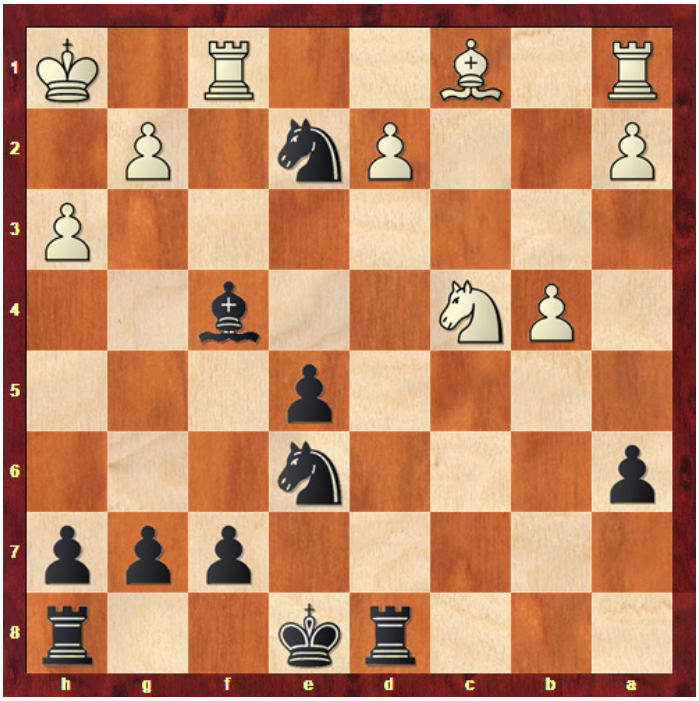

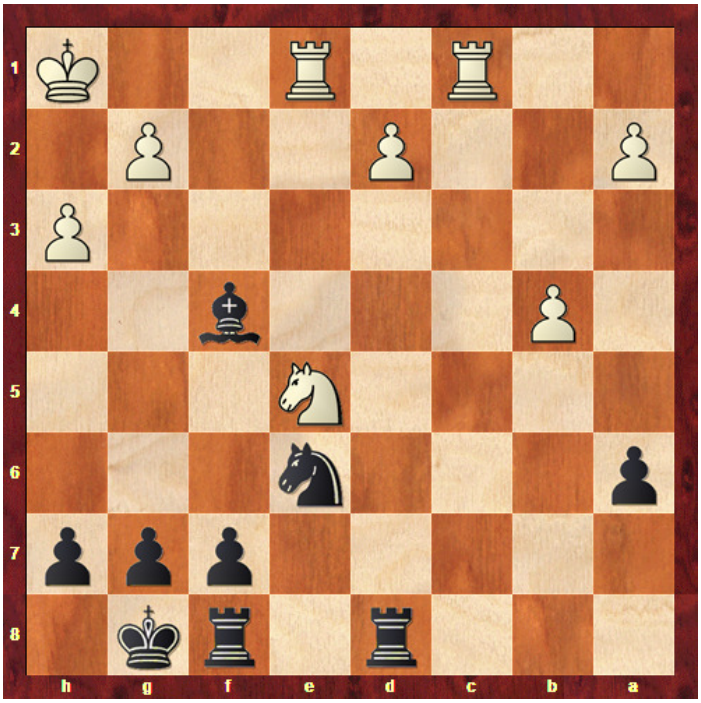

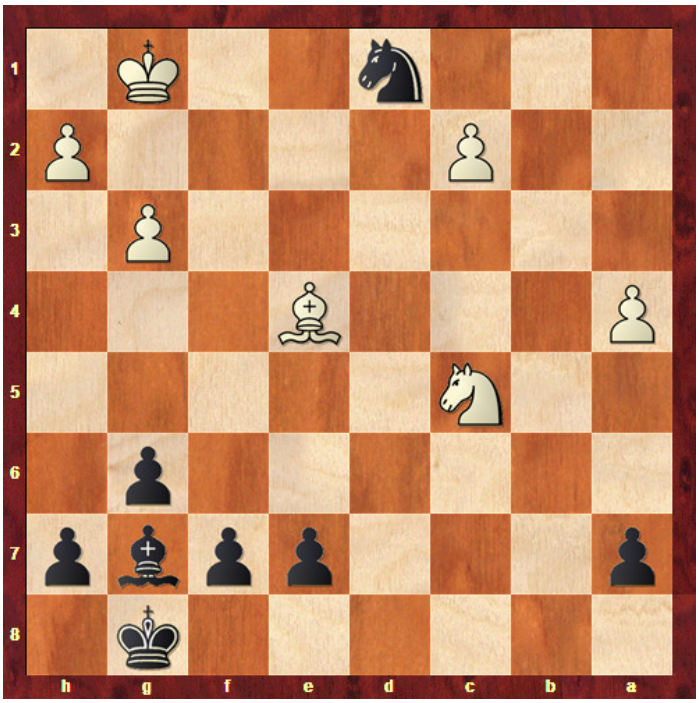

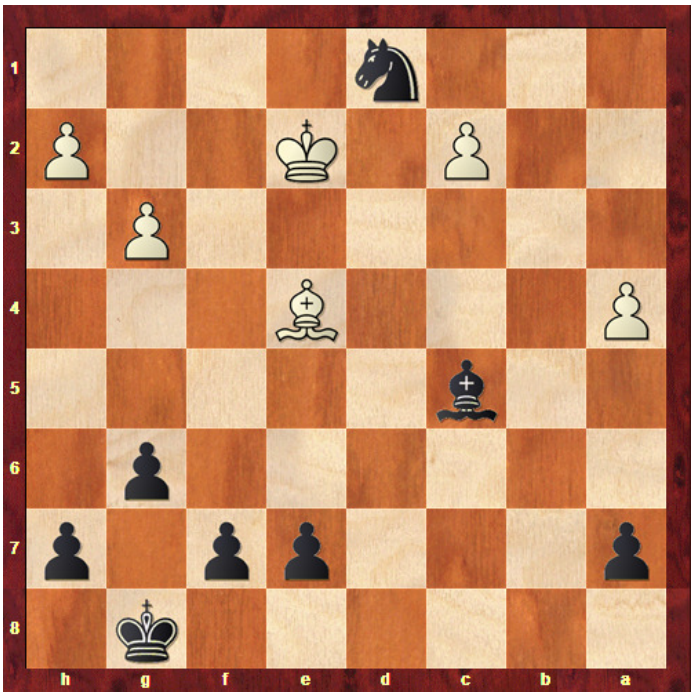

Forks #10

Directions: You are playing as the color that is set up at the bottom of each board position. Find the correct move that makes use of the chess concept called Forks and explain why this move is a strong move.

©2018 www.hendermonger.com

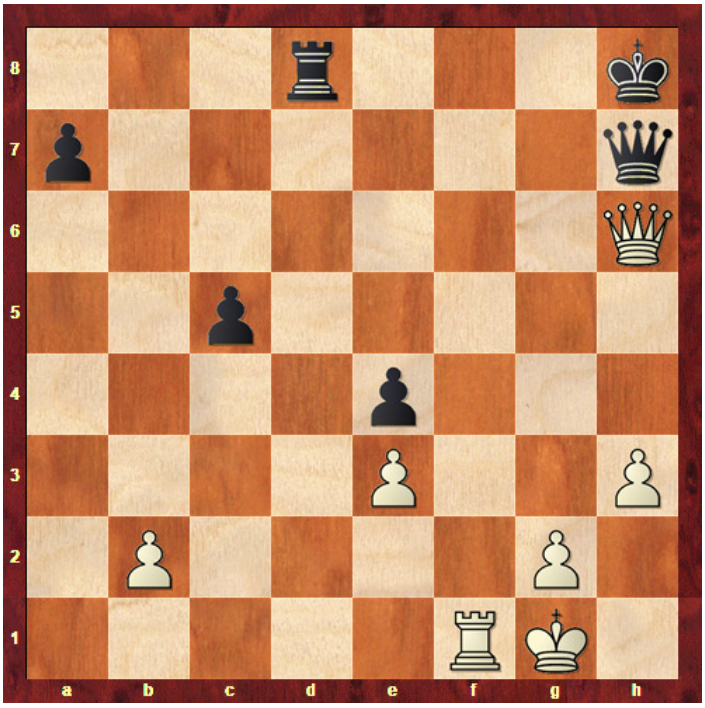

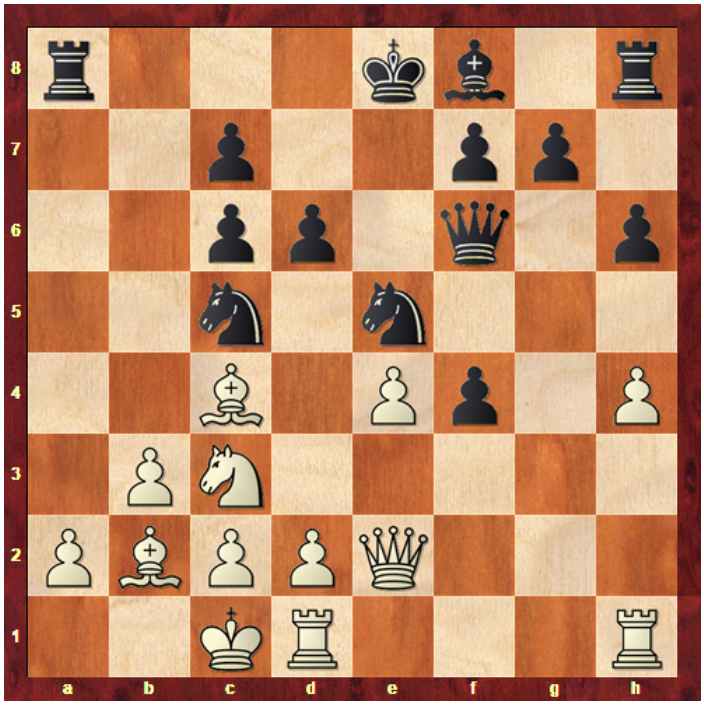

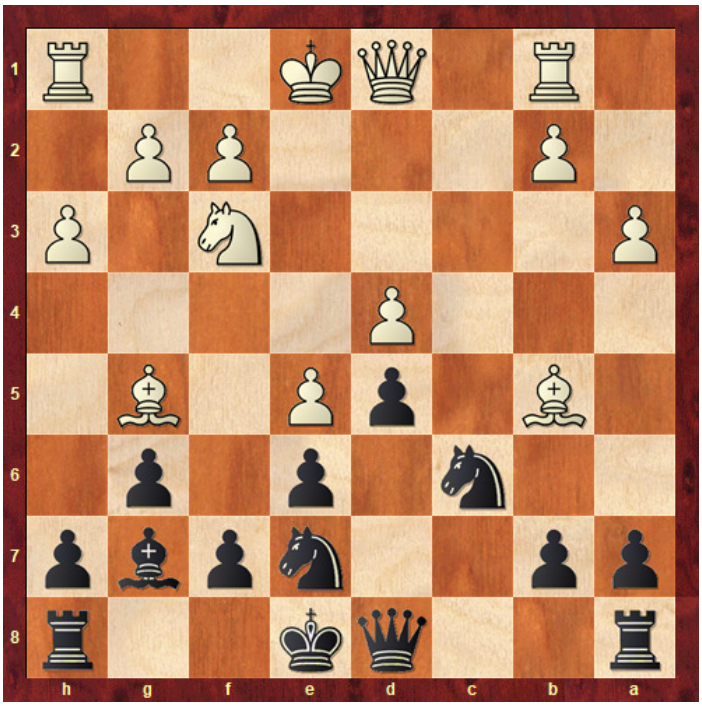

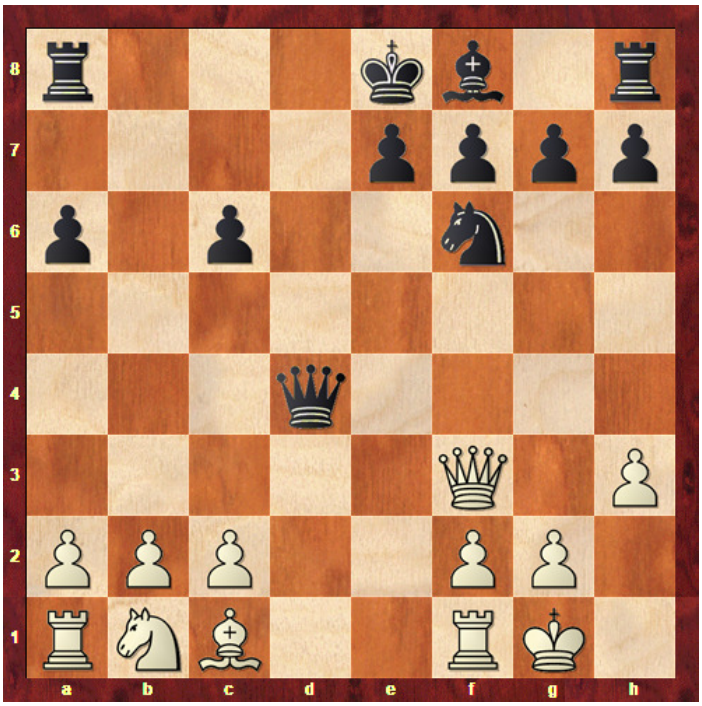

Forks #11

Directions: You are playing as the color that is set up at the bottom of each board position. Find the correct move that makes use of the chess concept called Forks and explain why this move is a strong move.

©2018 www.hendermonger.com